Table of times

12-hour clock	24-hour clock
9:27am	
	09:35
2:15pm	
	15:30
6:45pm	
	23:12

© Hamilton Trust

Time Bingo Sheet 1

6:50	3:55	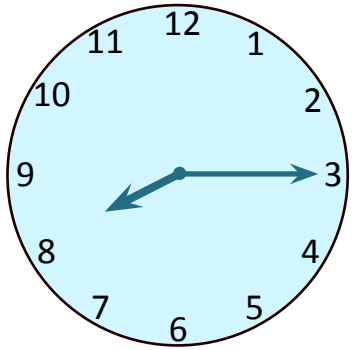	12:30
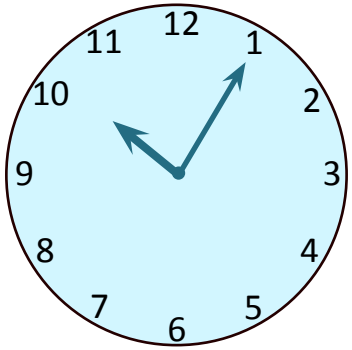	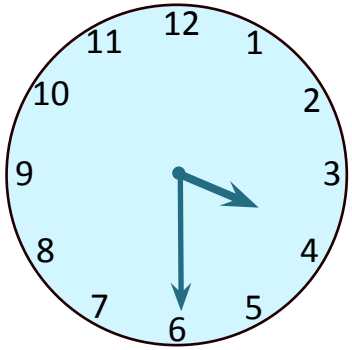	11:25	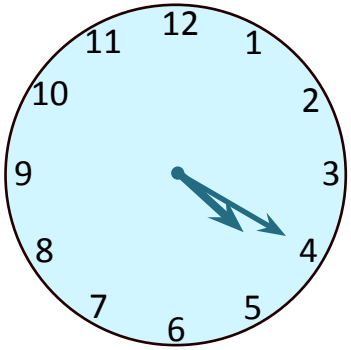
2:45	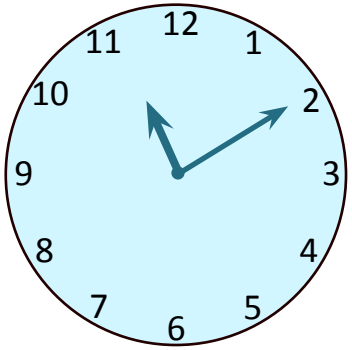	6:40	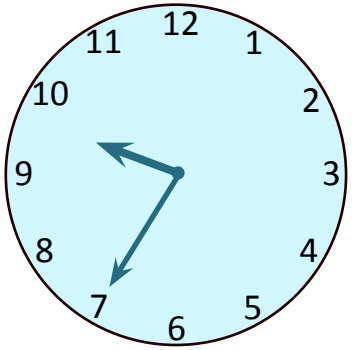

© Hamilton Trust

Time Bingo Sheet 2

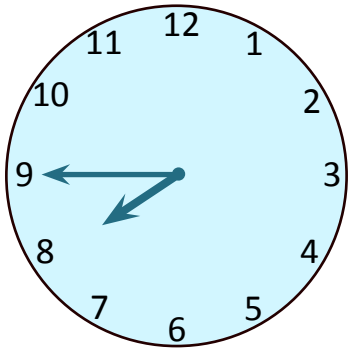

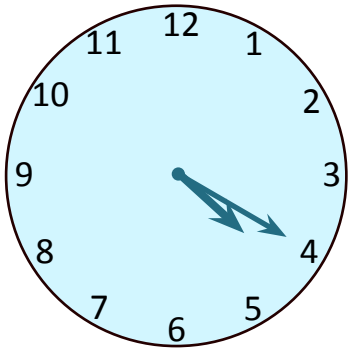

12:00

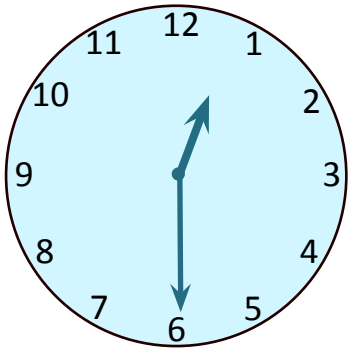

10:05

3:40

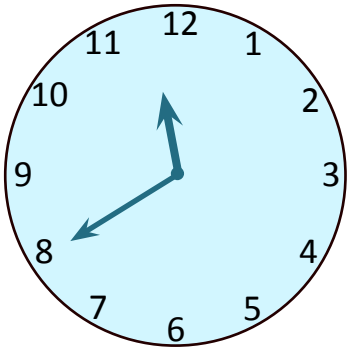

4:55

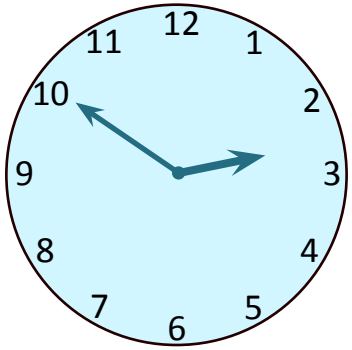

11:10

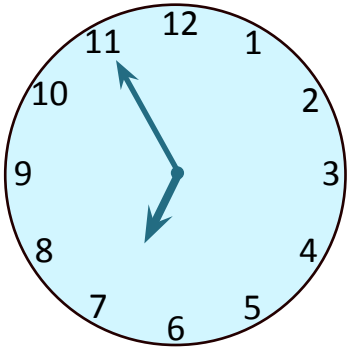

9:35

© Hamilton Trust

Time Bingo Sheet 3

7:45	4:55	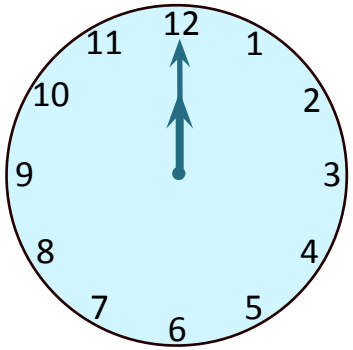	12:30
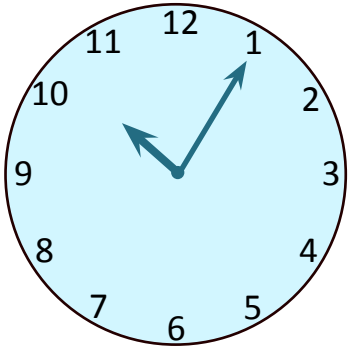	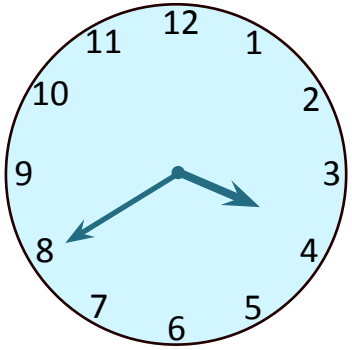	11:40	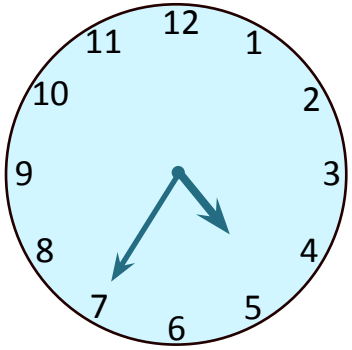
2:50	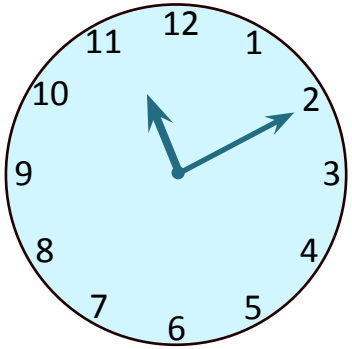	6:55	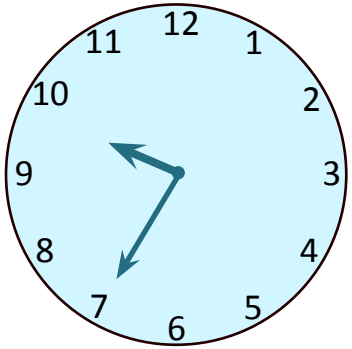

© Hamilton Trust

Time Bingo Sheet 4

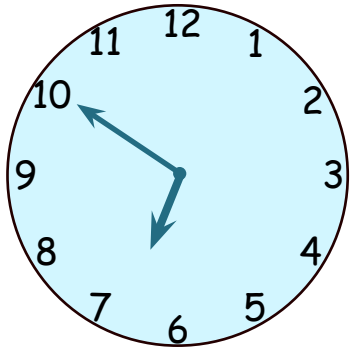

4:55

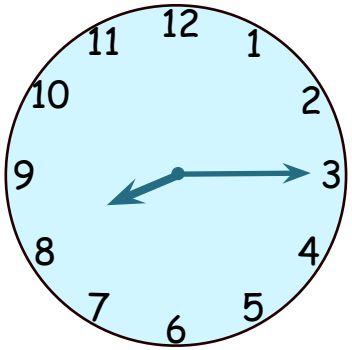

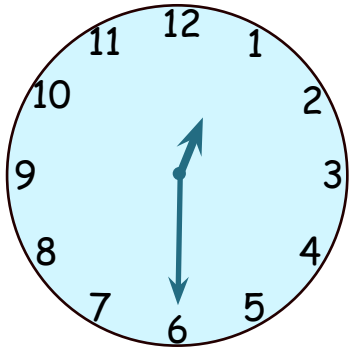

10:05

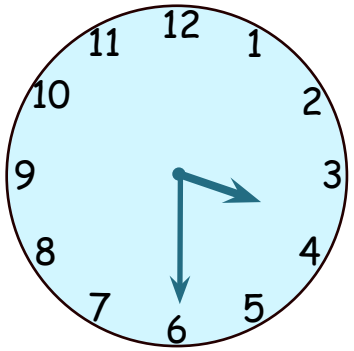

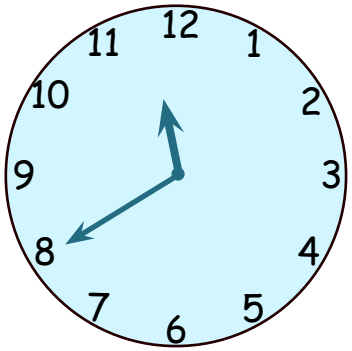

4:35

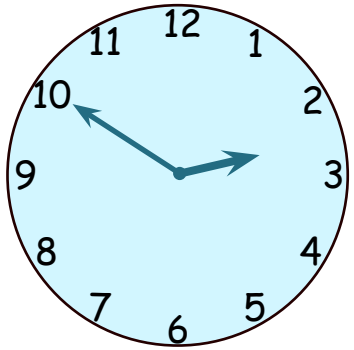

11:10

6:55

9:35

© Hamilton Trust

TV guide

Complete the digital (12-hour and 24-hour) and analogue times for the start times of these programmes.

Digital 12-hour	Digital 24-hour	Analogue	Programme	Duration
10:00am	10:00	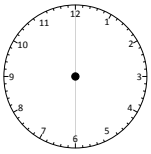	Dragons	20 minutes
		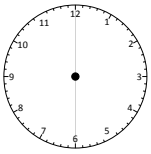	Art Ninja	30 minutes
		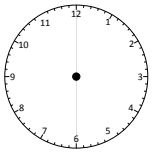	Secret Life of Boys	25 minutes
		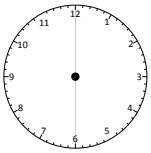	Shaun the Sheep Movie	1hour 30 minutes
		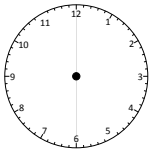	Dangermouse	15 minutes
		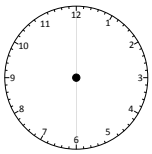	The Zoo	10 minutes
		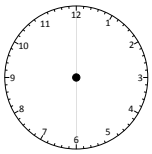	Creeped Out	25 minutes
		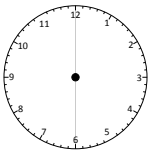	The Deep	30 minutes

What time does The Deep finish?

© Hamilton Trust

12-hour and 24-hour times from midday

12-hour format	24-hour format
12:00 midday	12:00
1:00pm	13:00
2:00pm	14:00
3:00pm	15:00
4:00pm	16:00
5:00pm	17:00
6:00pm	18:00
7:00pm	19:00
8:00pm	20:00
9:00pm	21:00
10:00pm	22:00
11:00pm	23:00

© Hamilton Trust

Units of time quiz

1. How many minutes are in an hour?
2. How many days are in a week?
3. How many seconds are in a minute?
4. How many days are in January?
5. How many days are in a year, (not a leap year)?
6. How many months are in a year?
7. How many days are in a leap year?
8. How many weeks are in a year?
9. Which is the shortest month?
10. How many days are in December?

© Hamilton Trust

Units of time quiz - answers

1. How many minutes are in an hour? 60
2. How many days are in a week? 7
3. How many seconds are in a minute? 60
4. How many days are in January? 31
5. How many days are in a year, (not a leap year)? 365
6. How many months are in a year? 12
7. How many days are in a leap year? 366
8. How many whole weeks are in a year? 52
9. Which is the shortest month? February
10. How many days are in December? 31

© Hamilton Trust

Train timetable

Ashburton	06:45	07:55	08:20	08:45
Beadle	07:25	08:30	08:55	09:20
Coalville	07:55	09:10	09:35	10:05
Devil's Lake	08:30	09:50	10:10	10:50
Evergreen	09:20	10:35	11:00	11:25

© Hamilton Trust